Combi-puzzel *biochemische structuren*

Je ziet 15 namen van belangrijke biochemische verbindingen en behorende structuren (A, B, C, enz). Zet de juiste letter voor de juiste naam.
Let op: kijk ook op de volgende bladzijde!

Letter	Naam	Structuur
	Aminozuur	A 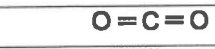
	ATP	B 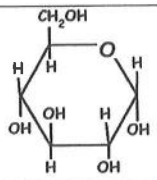
	Desoxyribose	C 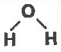
	Dipeptide	D 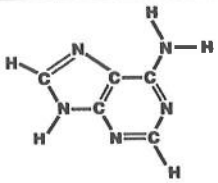
	Disacharide	E 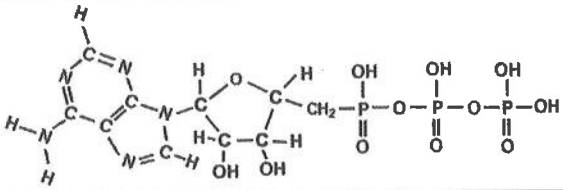
	Ethanol (alcohol)	F 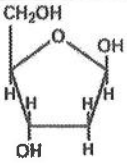
	Fosfolipide	G 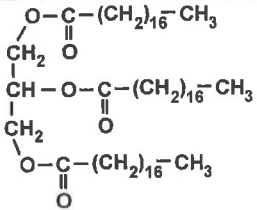
	Glucose	H 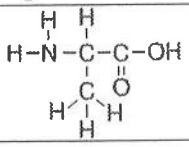
	koolstofdioxide	I 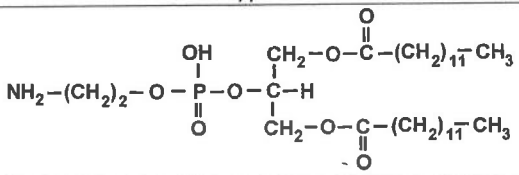
	Methaan	J 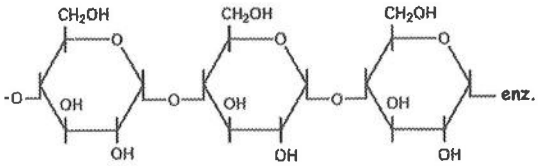

	Nucleotide	K	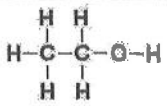
	Stikstofbase (adenine)	L	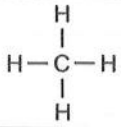
	Vet	M	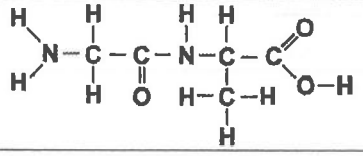
	Water	N	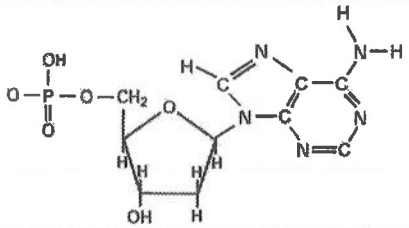
	Zetmeel	O	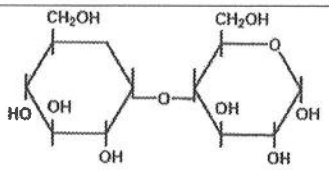

Opplossing Combi-puzzel *biochemische structuren*

Letter	Naam	Structuur
H	Aminozuur	A 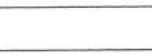
E	ATP	B 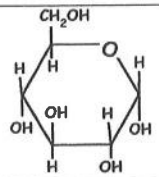
F	Desoxyribose	C 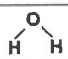
M	Dipeptide	D 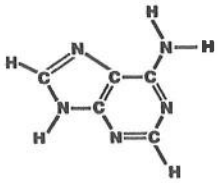
O	Disacharide	E 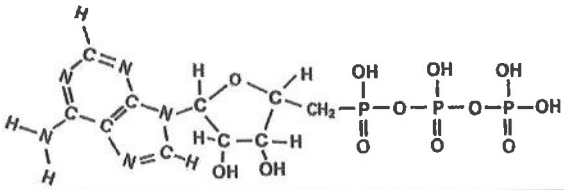
K	Ethanol (alcohol)	F 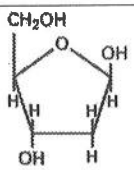
I	Fosfolipide	G 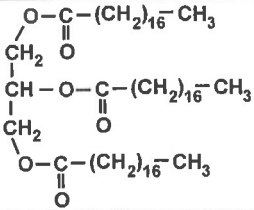
B	Glucose	H 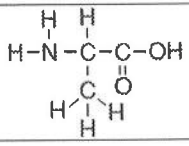
A	Koolstofdioxide	I 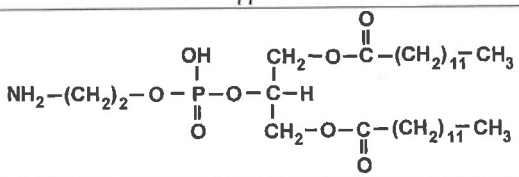
L	Methaan	J 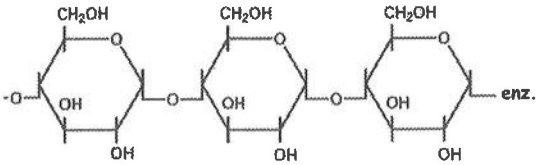
N	Nucleotide	K 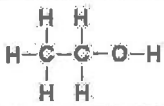

D	Stikstofbase (adenine)	L	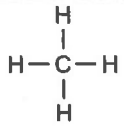
G	Vet	M	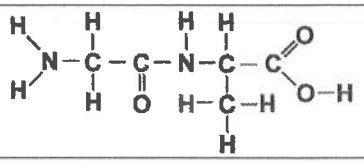
C	Water	N	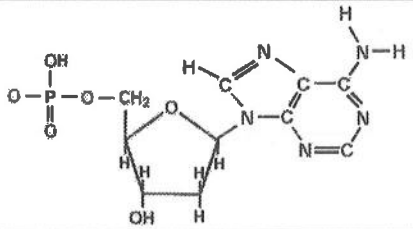
J	Zetmeel	O	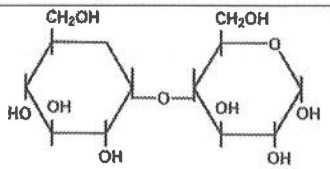